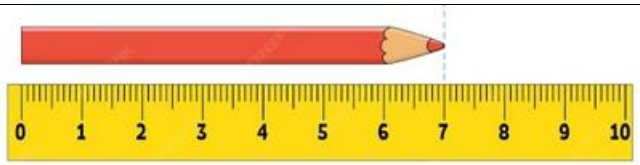	The pencil is _____ cm long.
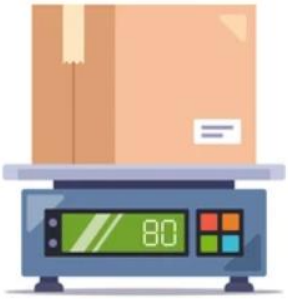	The box weighs _____ grams.
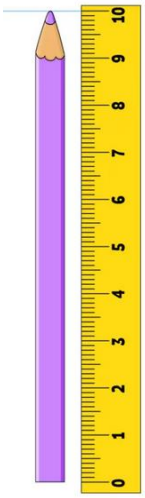	The height of the pencil is _____ cm.
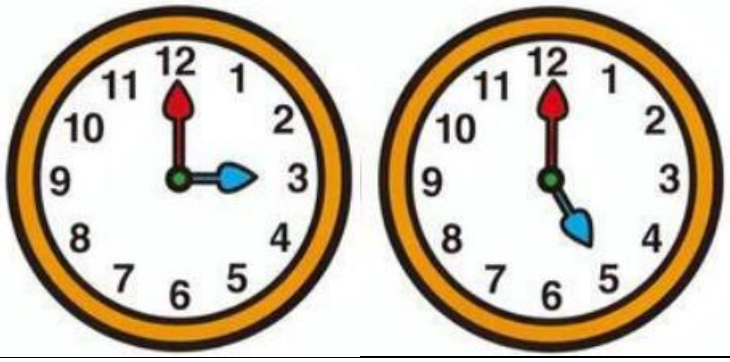	From 3 pm to 5 pm on the same day there have passed _____ hours.
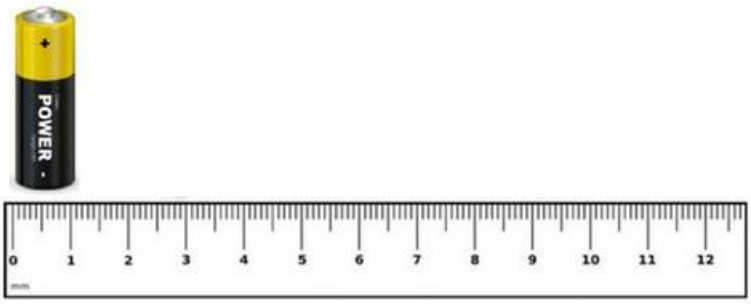	The battery is _____ cm wide.